--> This section from "Global Issues in Englsih" by Tim Grose http://world-issues.net

# Pairwork Quiz

**A**

Exercise 1: Ask Student B these questions. The correct answers are in **bold** print.

1. In Zimbabwe, how many people die every day from AIDS?
   a. 25 b. 120 **c. 200**

2. What percentage of adults in Botswana are infected with AIDS?
   a. 15.7% **b. 35.2%** c. 50.3%

3. How many Africans died of AIDS up until 1999?
   a. 7.2 million **b. 13.7 million** c. 19.4 million

Exercise 2:

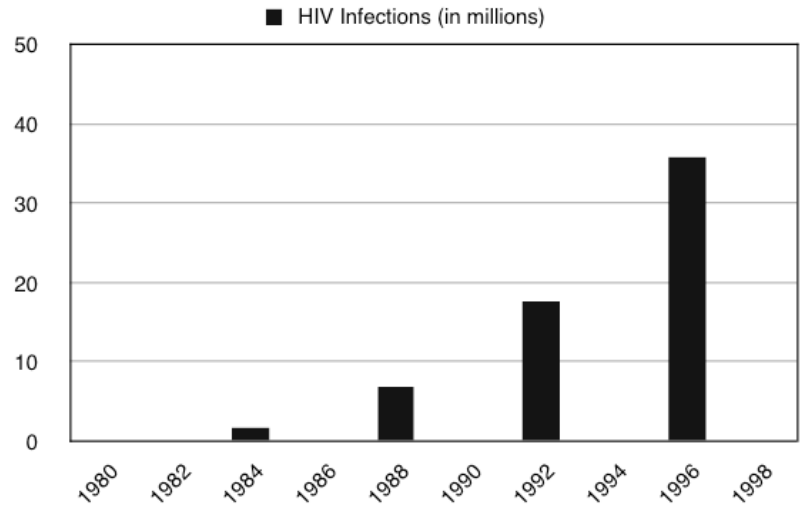

Ask Student B about the missing totals below (graph shows cases worldwide):

0.1 1.9 6.9 17.8 35.8

---

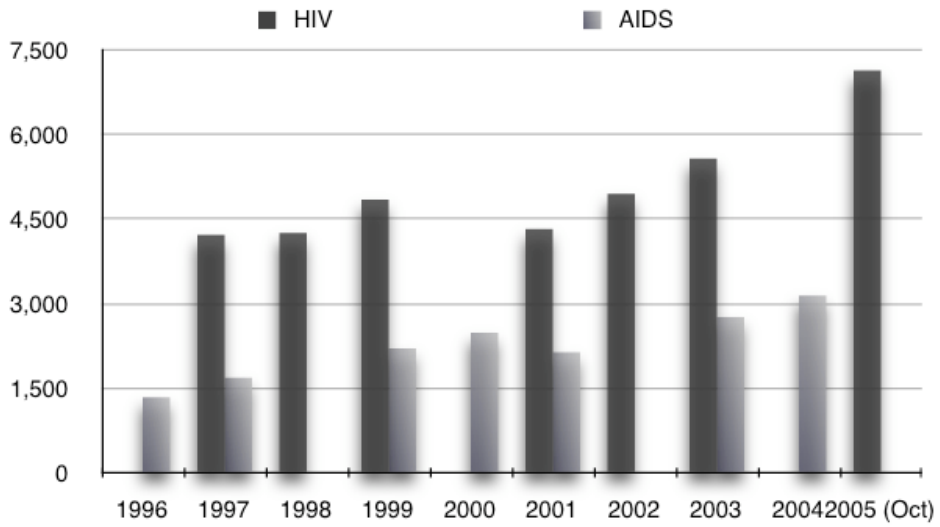

And in Japan...

HIV/AIDS Cases in Japan 1996-2005 (Source: http://api-net.jfap.or.jp/mhw/survey/mhw_survey.htm)

4,232 4,877 2,157 5,573 7,143

Note:
From 2001 the Ministry of Health, Labor & Welfare totals separately roughly 1,430 cases of HIV contracted through infected blood products

# Pairwork Quiz

**B**

--> This section from "Global Issues in Englsih" by Tim Grose http://world-issues.net

Exercise 1: Ask Student A these questions. The correct answers are in **bold** print.

1. What percentage of people in sub-Saharan Africa with AIDS are women?
   a. 23% b. 38% **c. 55%**

2. What percentage of the world's AIDS patients are American?
   **a. 3%** b. 11% c. 22%

4. Money is spent on AIDS care, AIDS prevention and AIDS research. What percentage is spent on prevention?
   **a. 14%b** b. 23% c. 63%

Exercise 2:

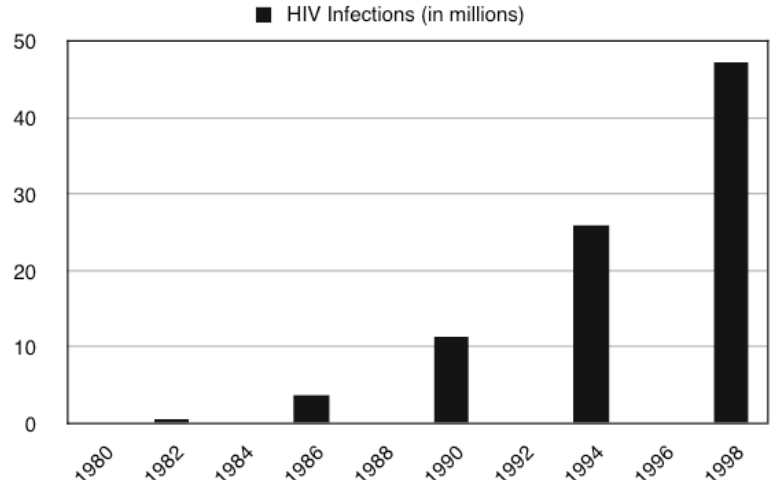

Ask Student A about the missing totals below (graph shows cases worldwide):

0.6 3.9 11.5 25.9 47.2

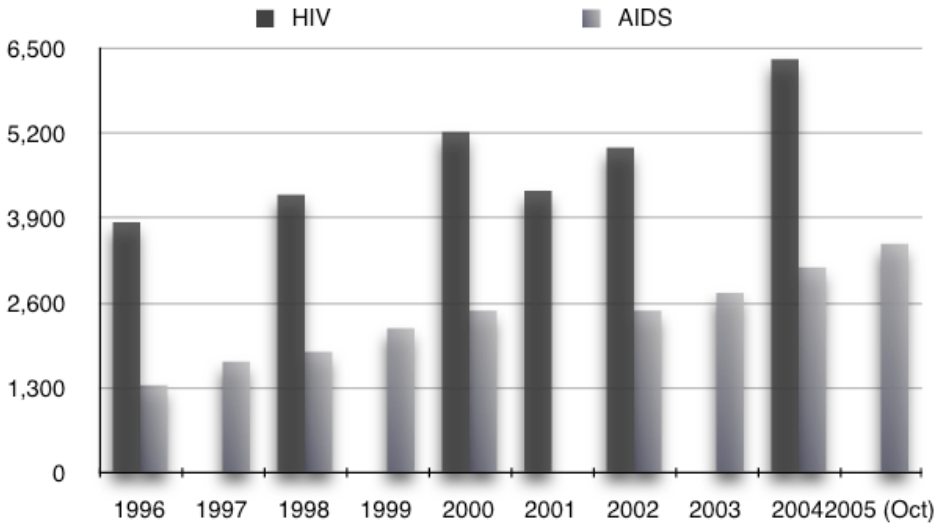

And in Japan...

HIV/AIDS Cases in Japan 1996-2005 (Source: http://api-net.jfap.or.jp/mhw/survey/mhw_survey.htm)

3,841 1,879 5,226 2,503 6,337 3,534

Note:
From 2001 the Ministry of Health, Labor & Welfare totals separately roughly 1,430 cases of HIV contracted through infected blood products